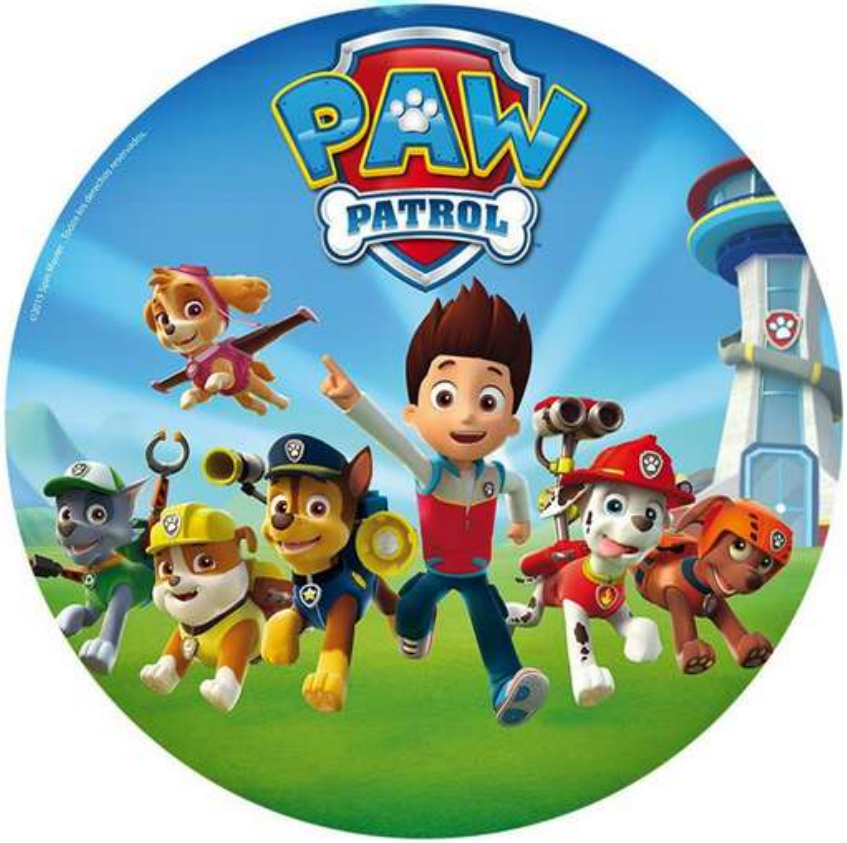

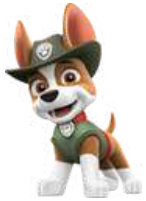

Busca su igual.

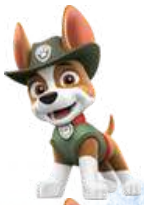

Puzles.

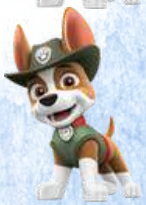

Contamos I y II.

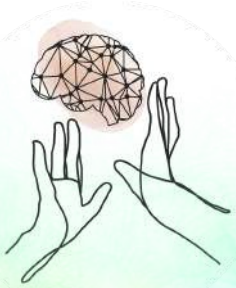

Mª Jesús Fdez. Editado Canva educación

BUSCA SU IGUAL

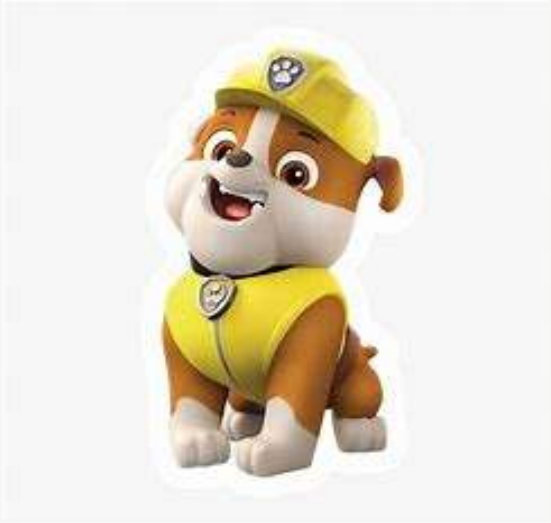

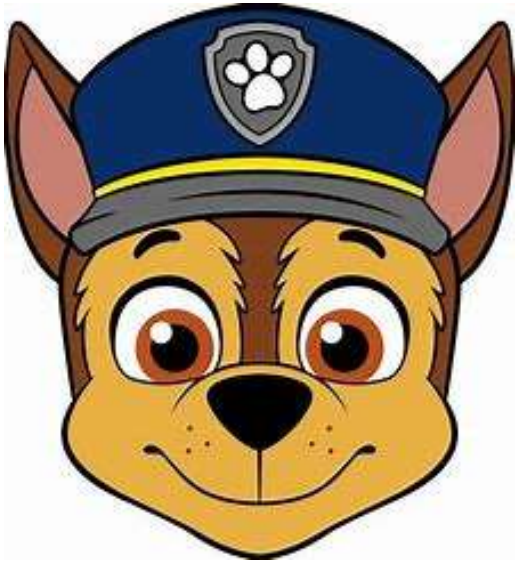

BUSCA SU IGUAL

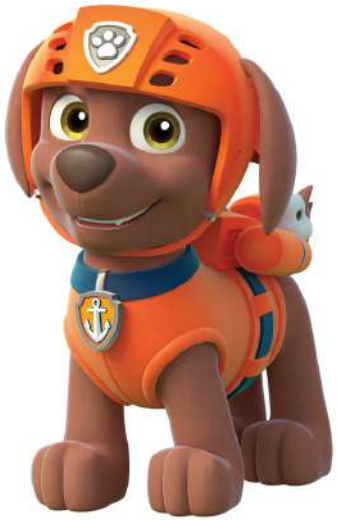

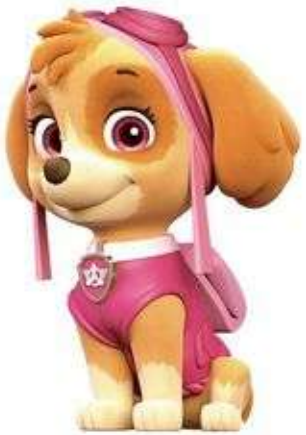

BUSCA SU IGUAL

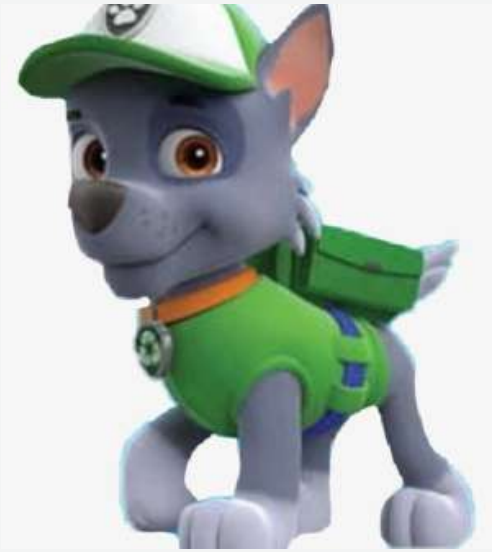

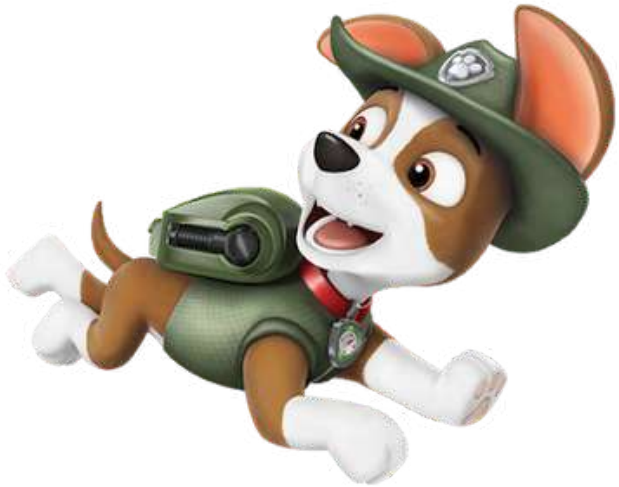

BUSCA SU IGUAL

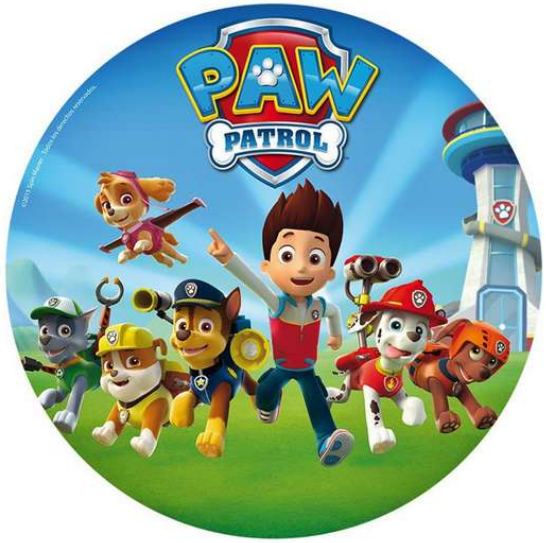

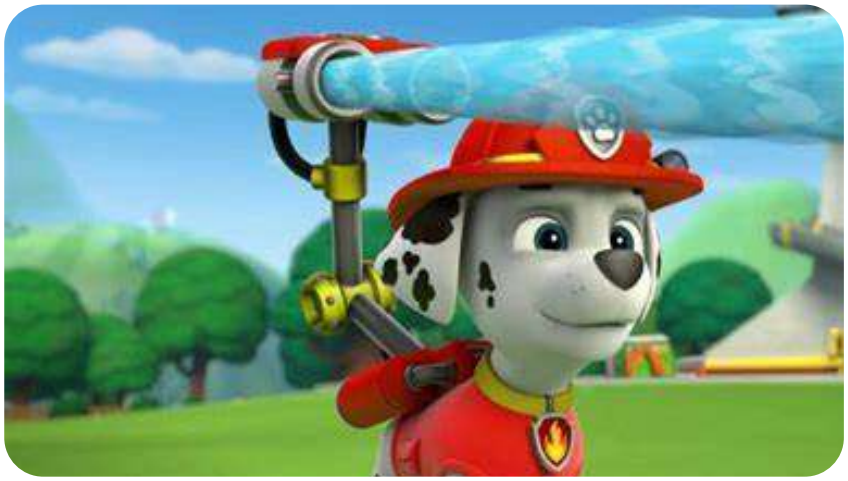

BUSCA SU IGUAL

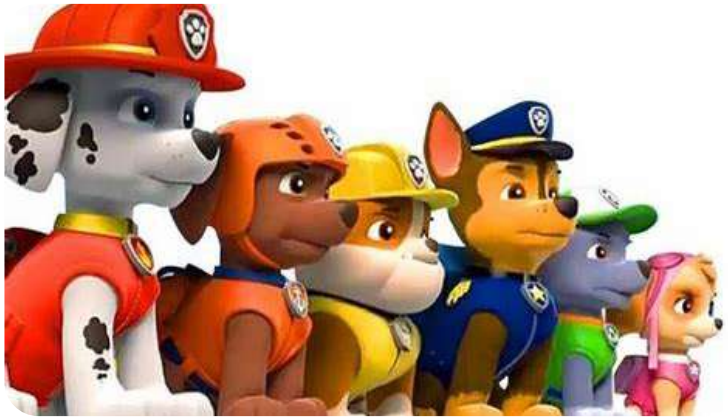

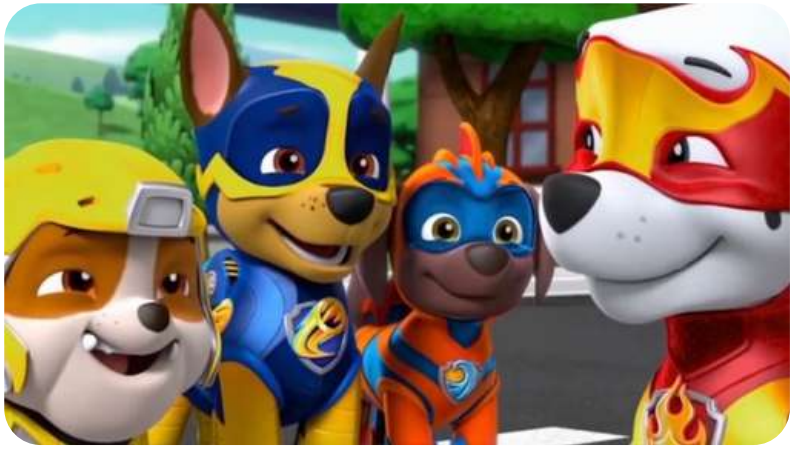

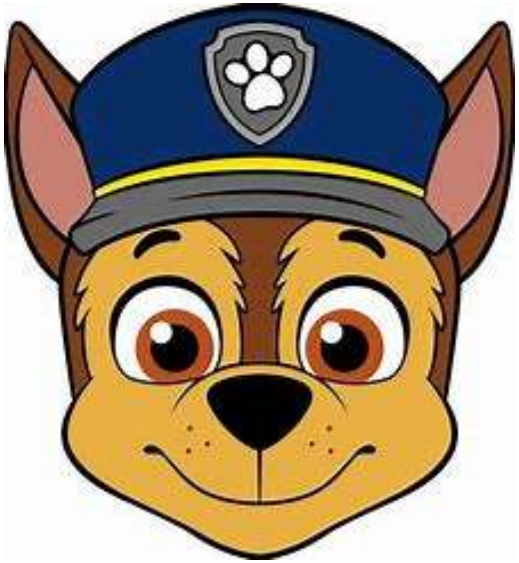

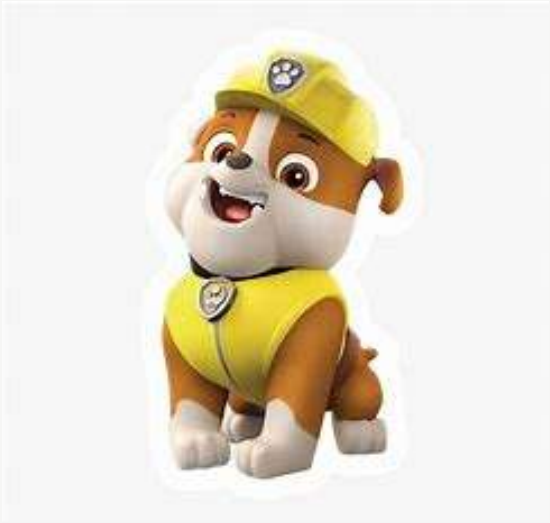

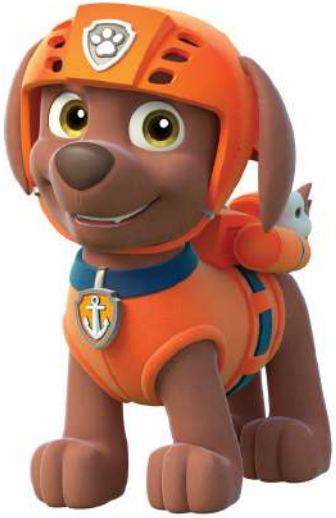

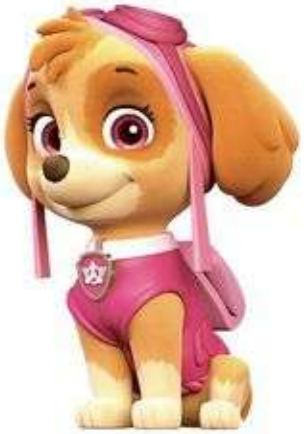

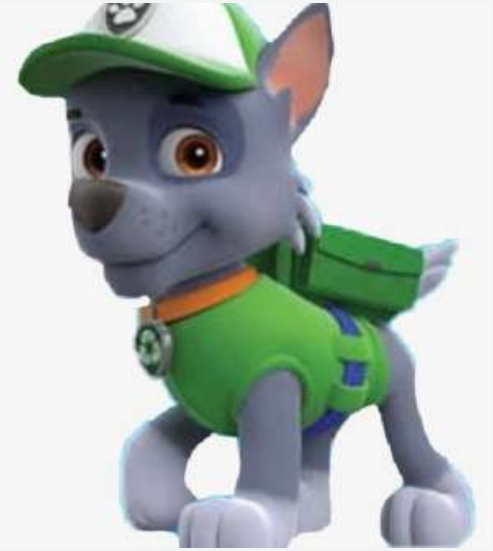

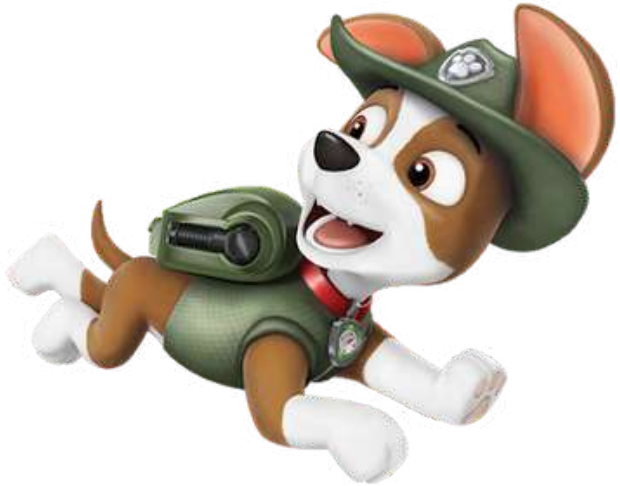

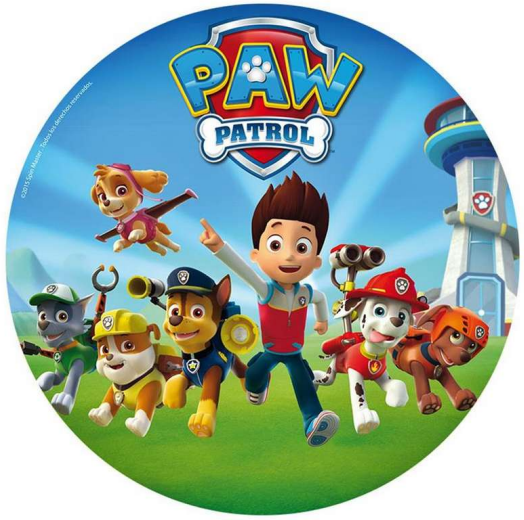
PAW
PATROL

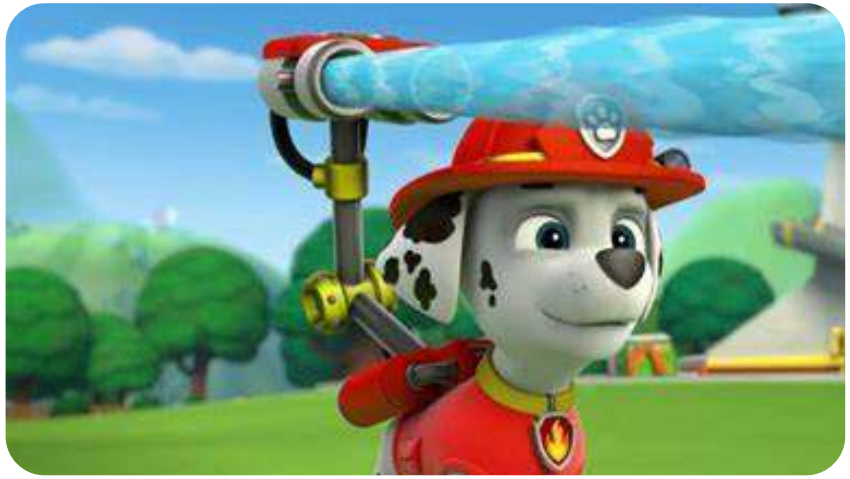

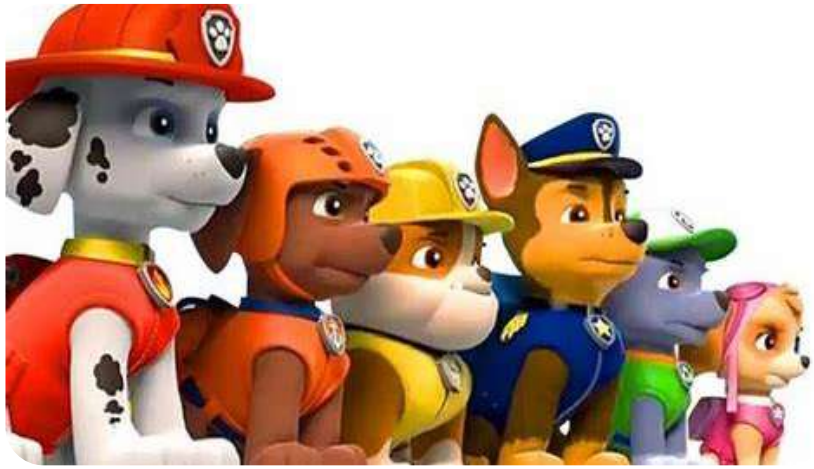

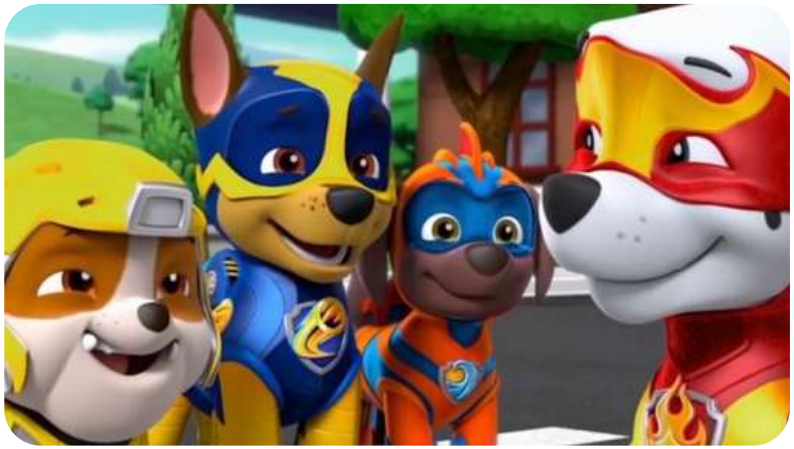

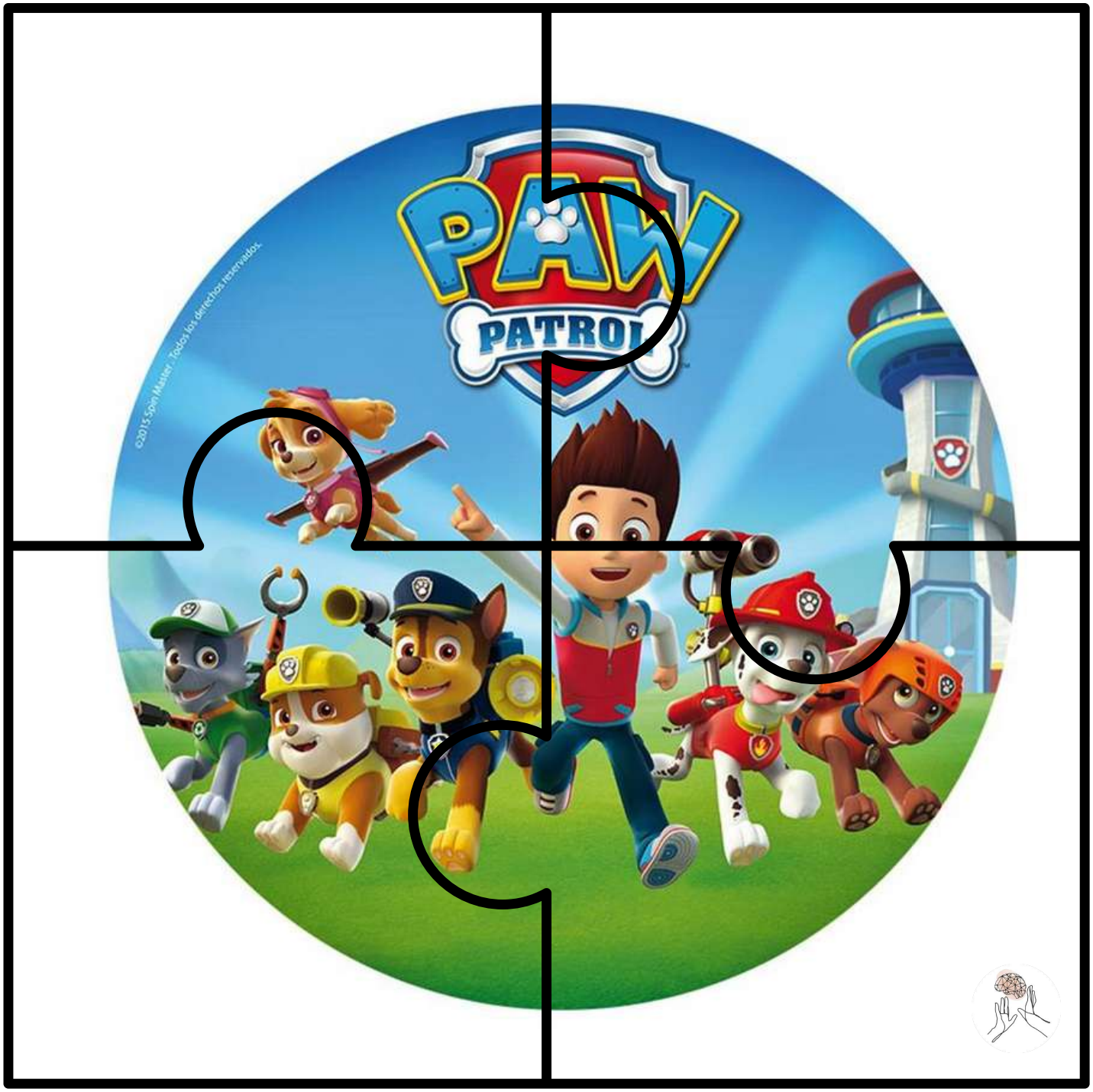

Mª Jesús Fdez. Editado Canva educación

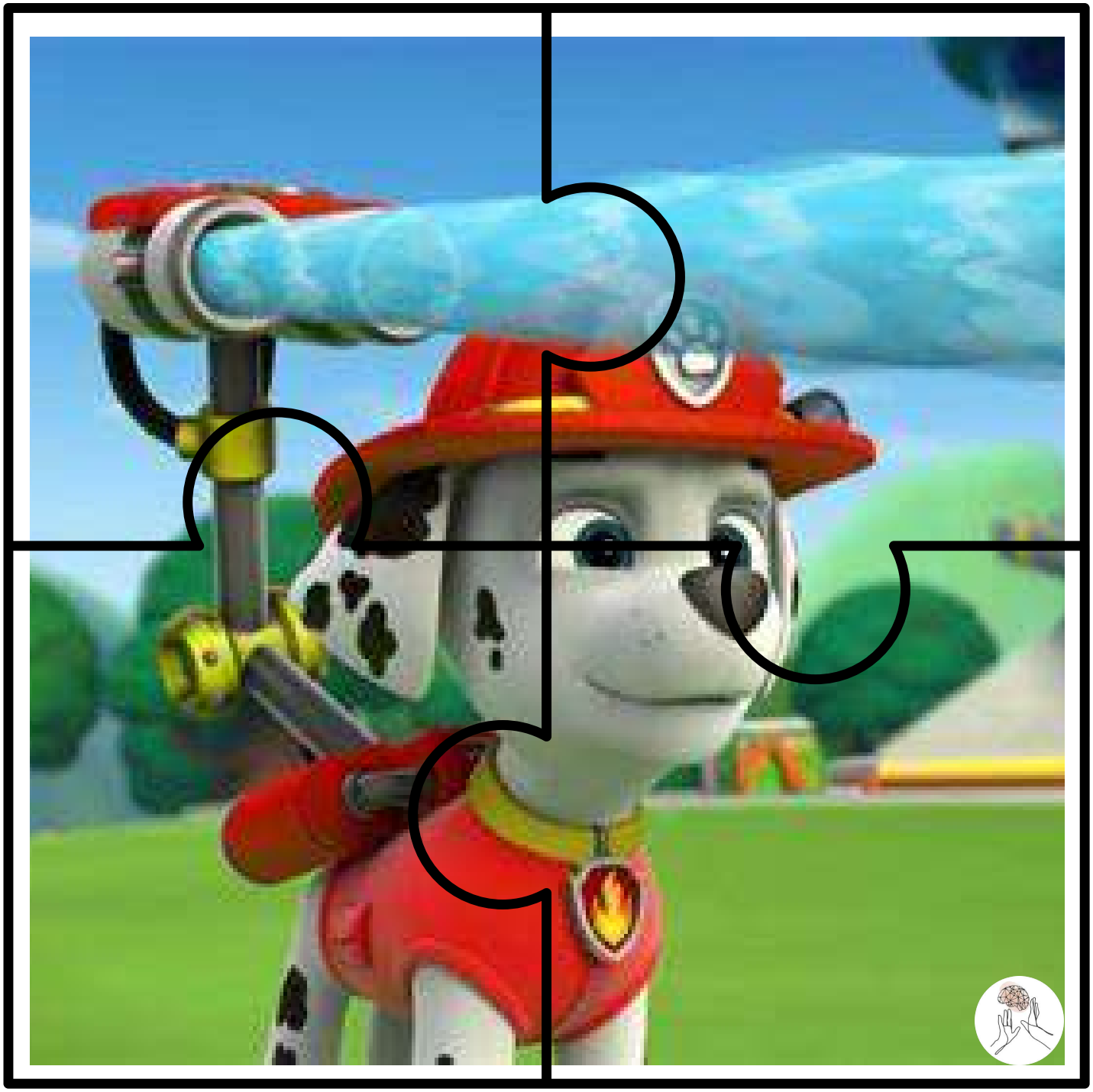

Mª Jesús Fdez. Editado Canva educación

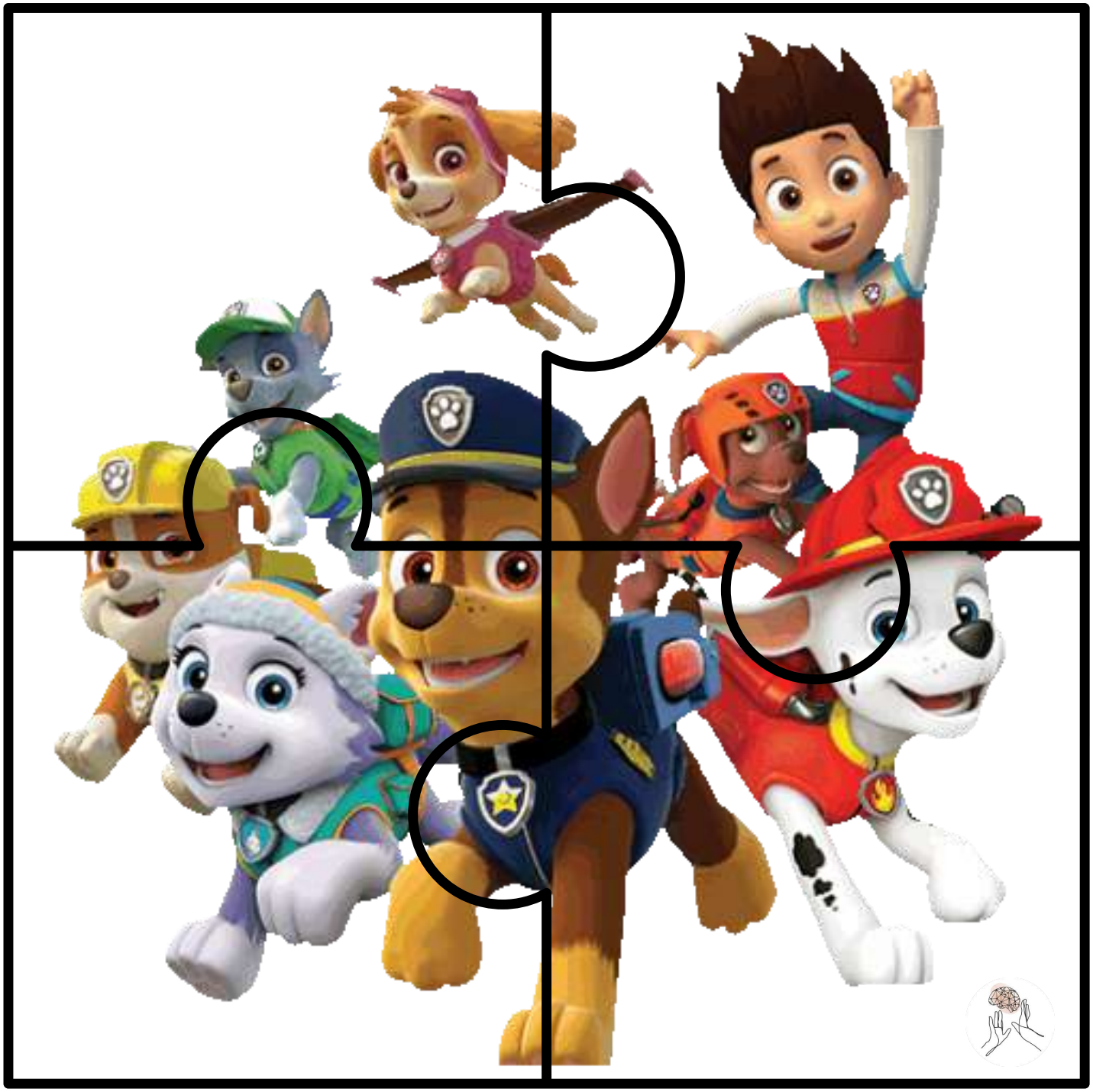

Mª Jesús Fdez. Editado Canva educación

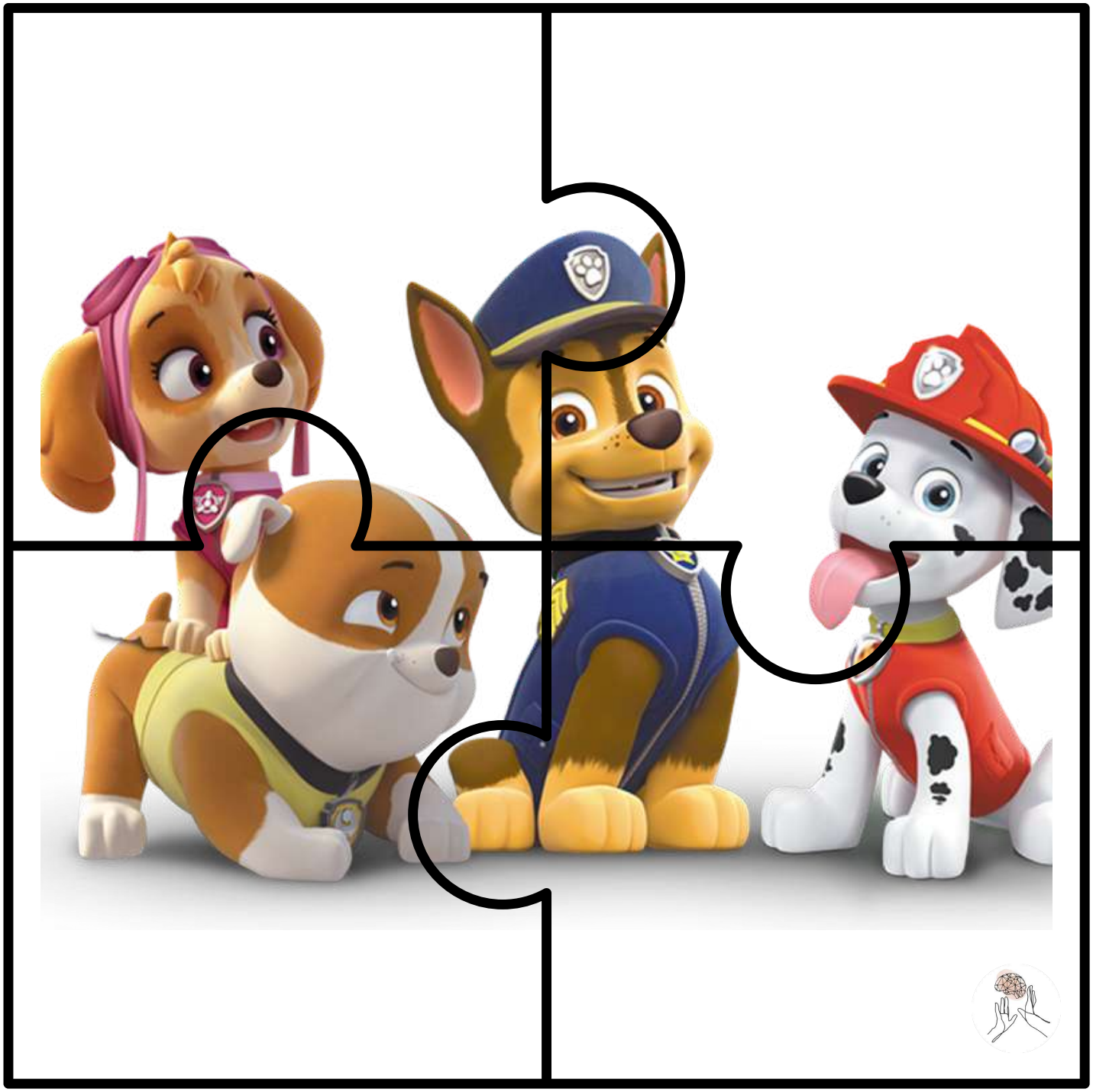

Mª Jesús Fdez. Editado Canva educación

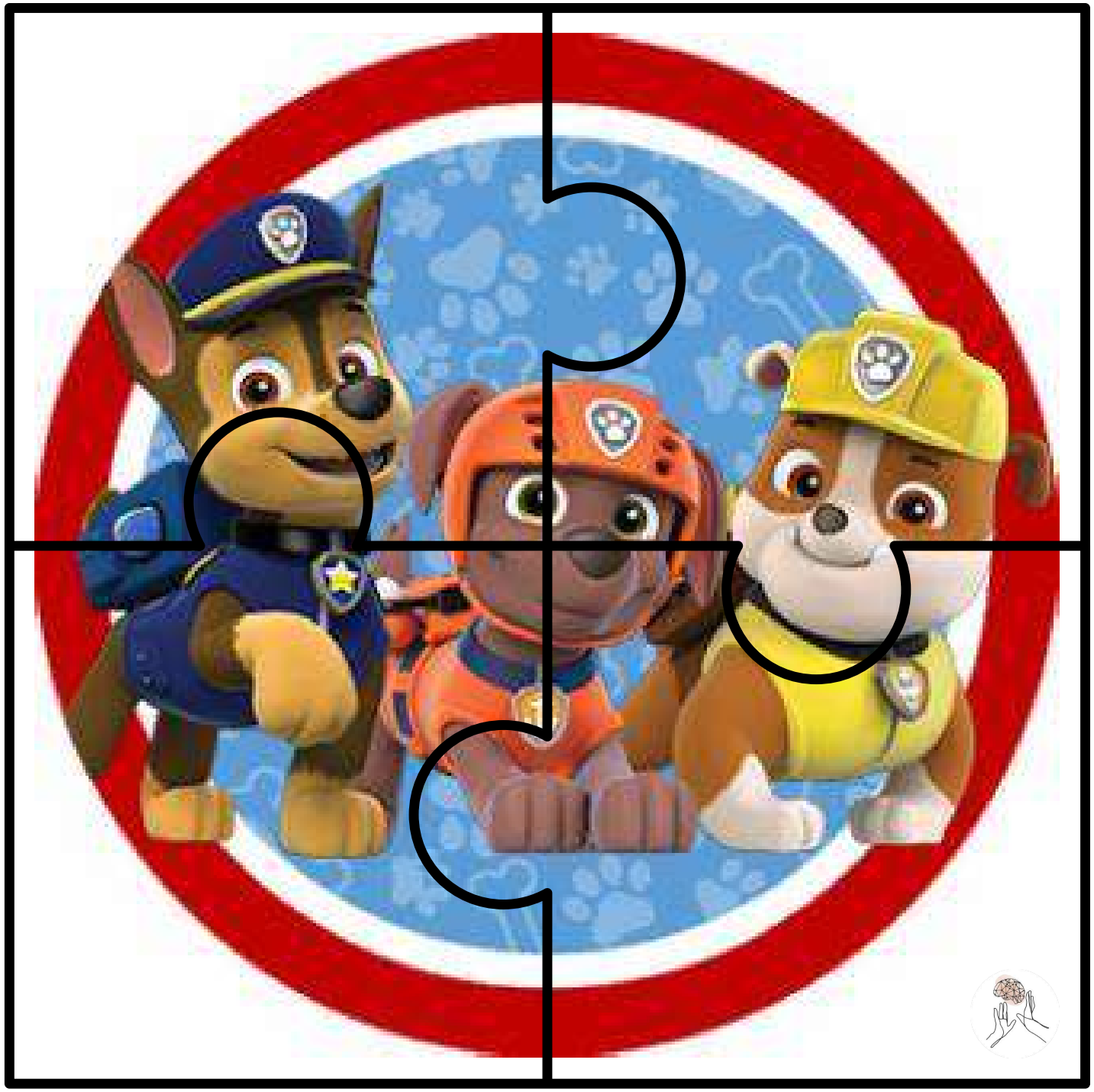

Mª Jesús Fdez. Editado Canva educación

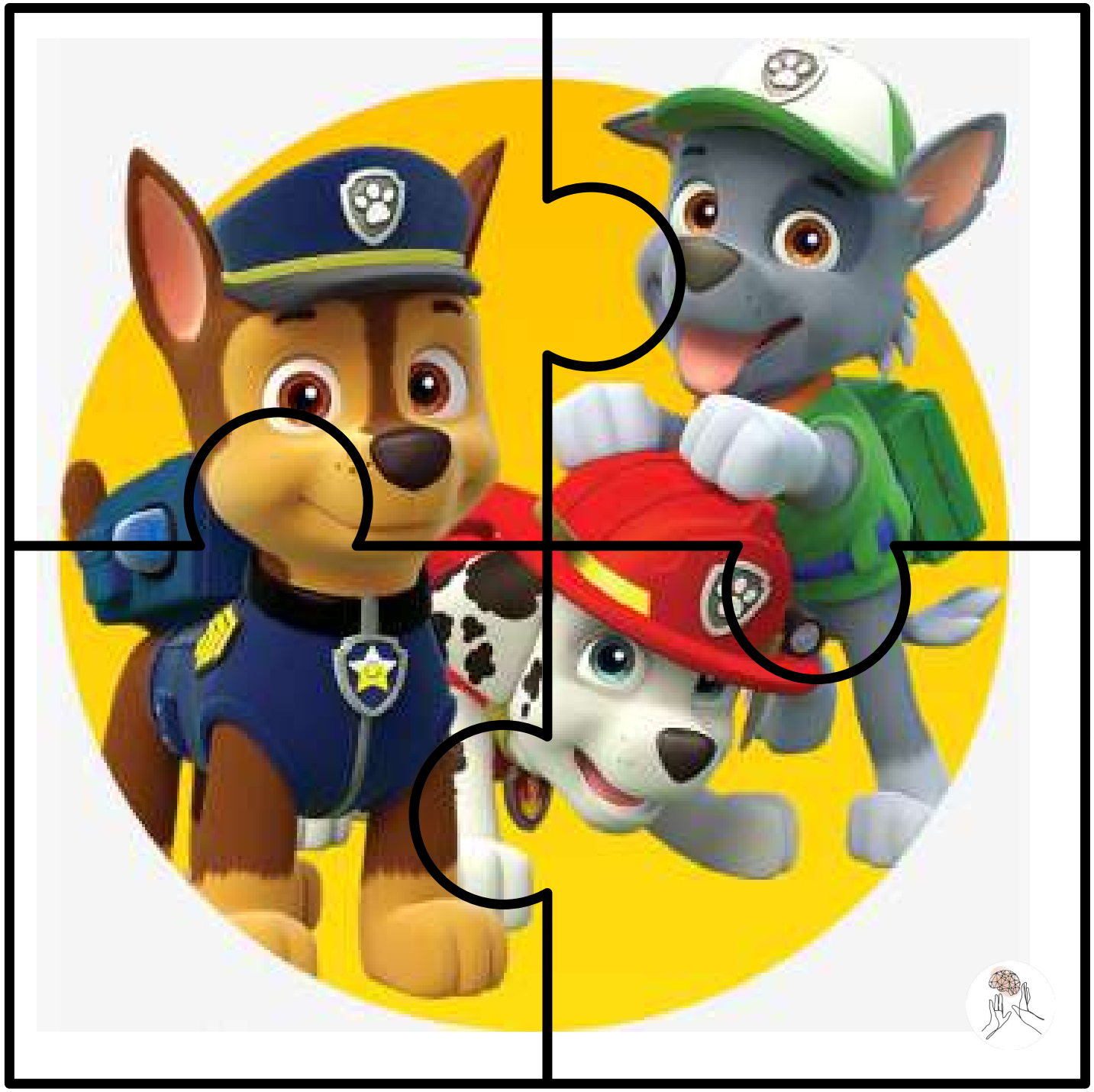

Mª Jesús Fdez. Editado Canva educación

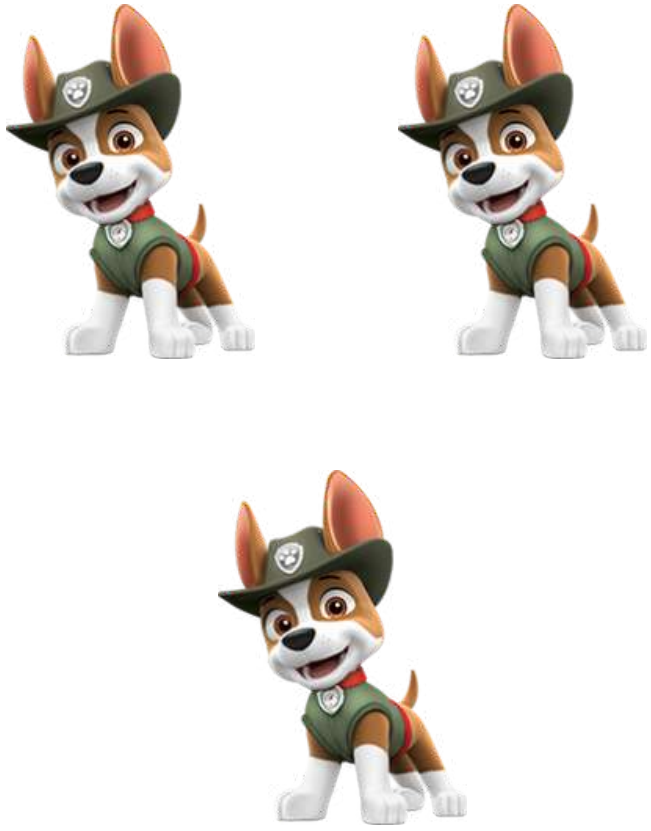

6	3	4

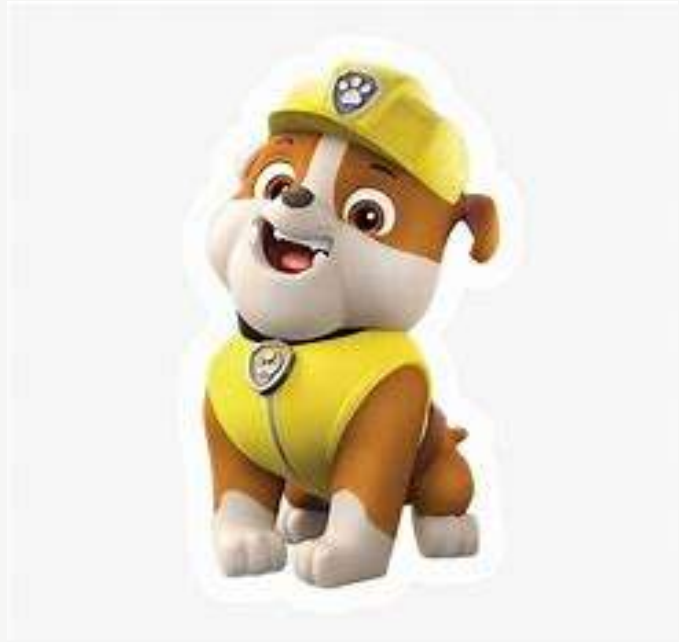

2	3	1

Mª Jesús Fdez. Editado Canva educación

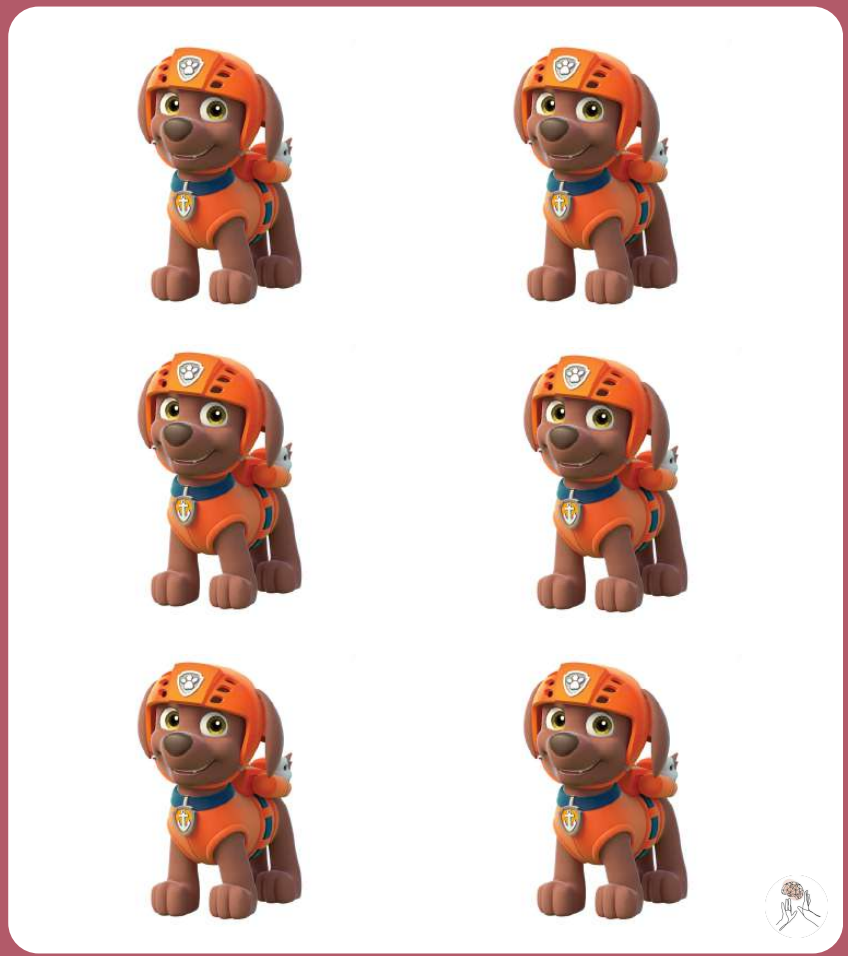

5	8	6

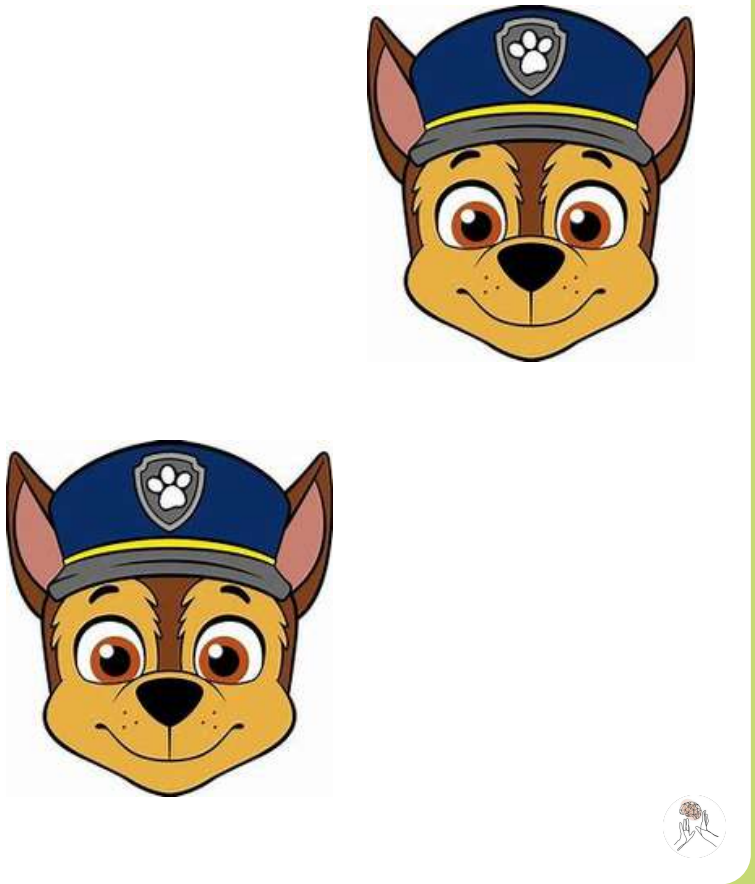

4	0	2

Mª Jesús Fdez. Editado Canva educación

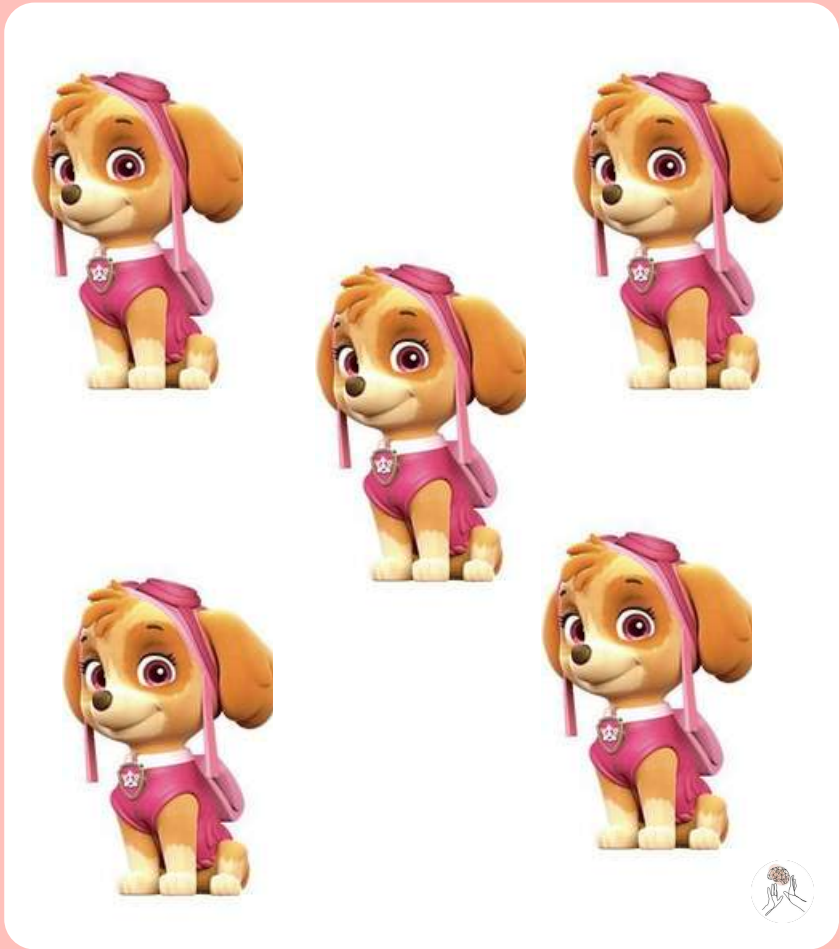

9	5	7

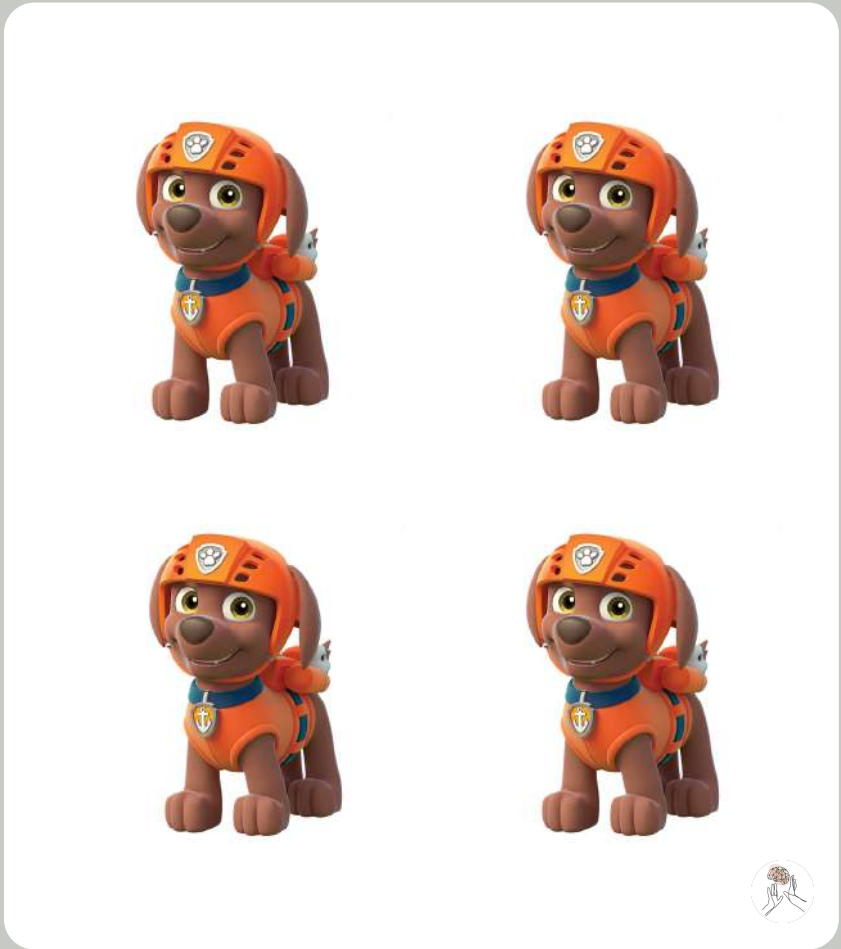

3	8	4

Mª Jesús Fdez. Editado Canva educación

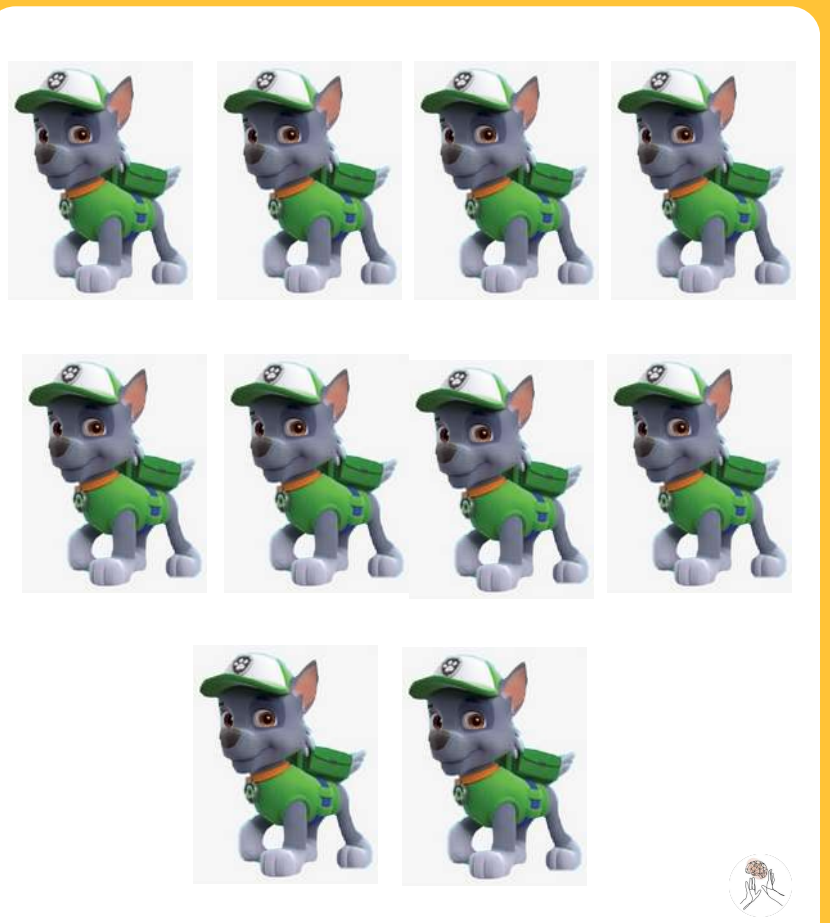

10	9	7

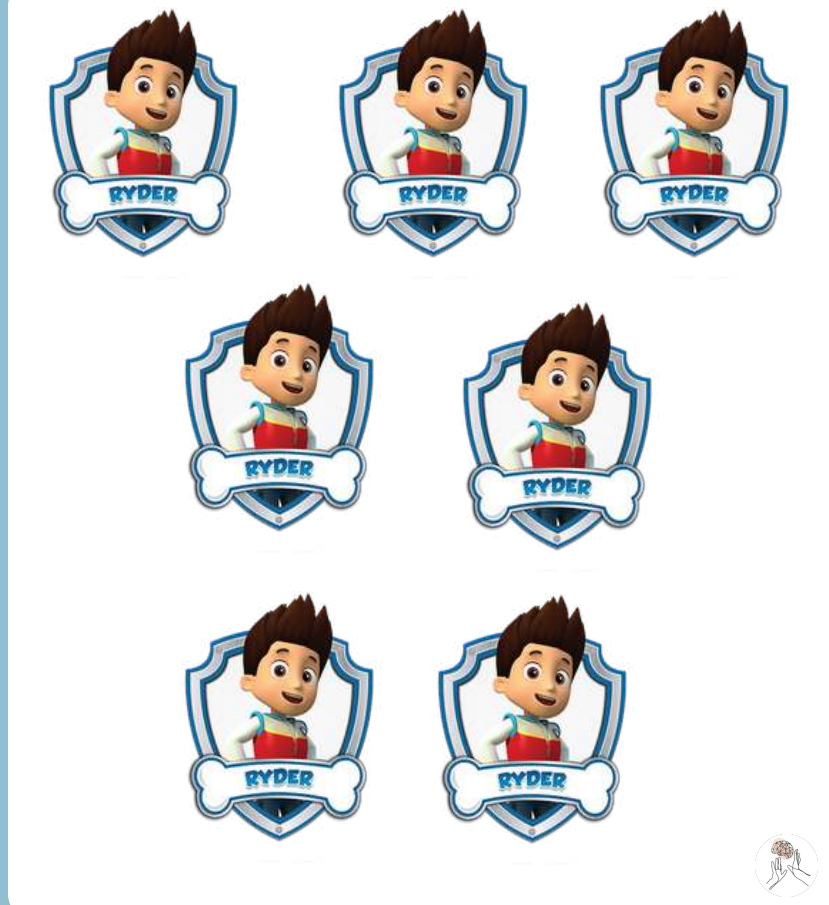

8	5	7

Mª Jesús Fdez. Editado Canva educación

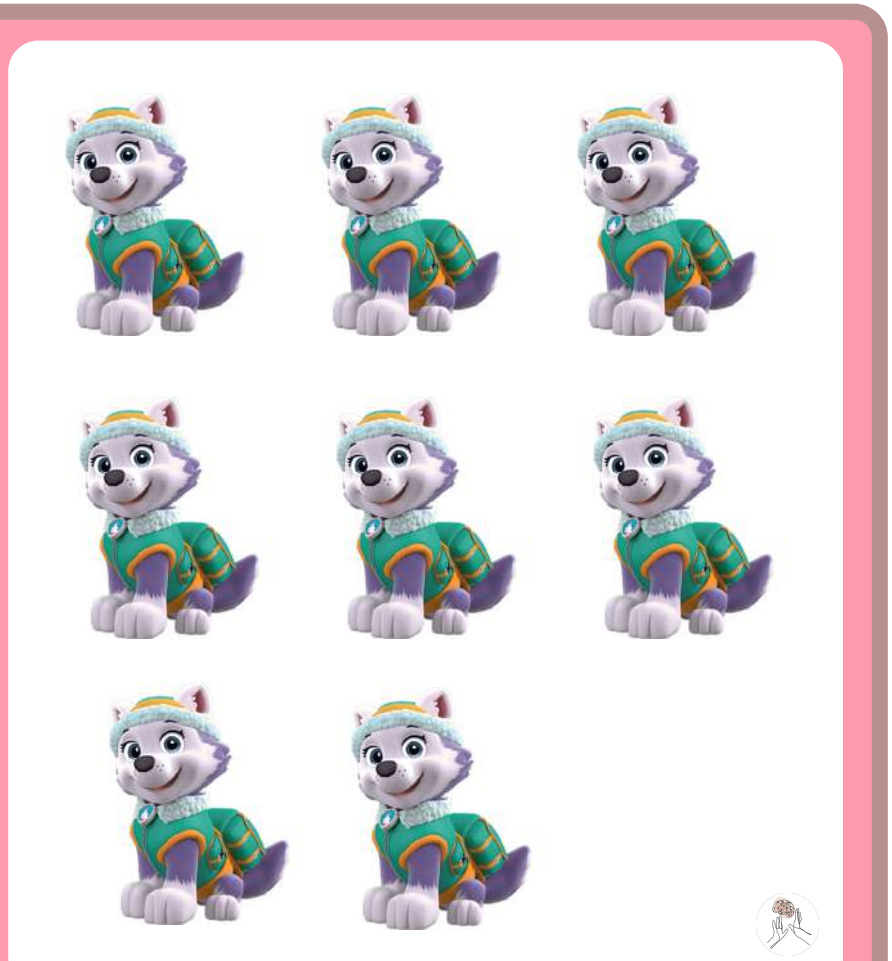

8	6	10

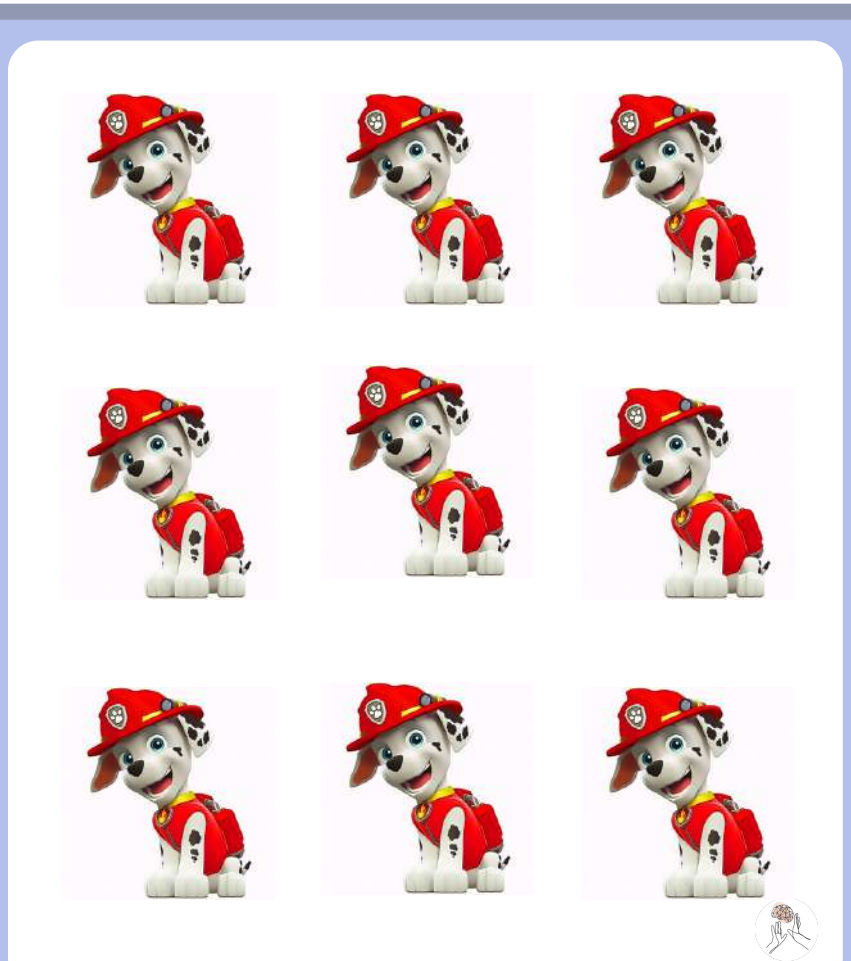

4	10	9

Mª Jesús Fdez. Editado Canva educación

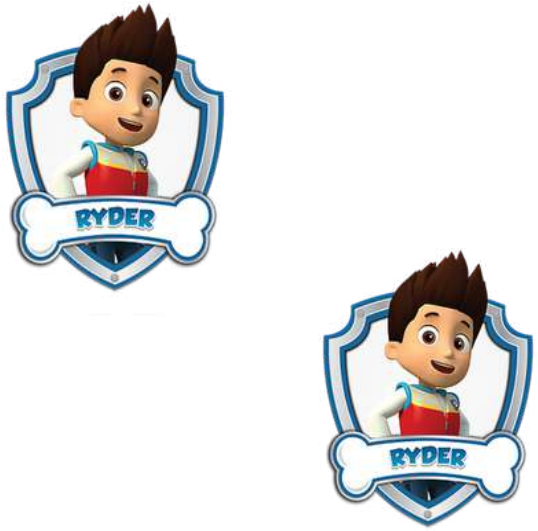

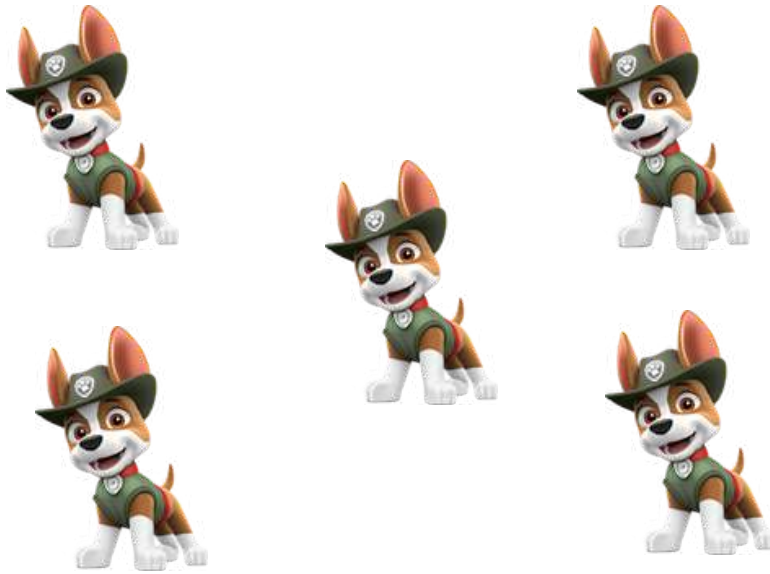

Mª Jesús Fdez. Editado Canva educación

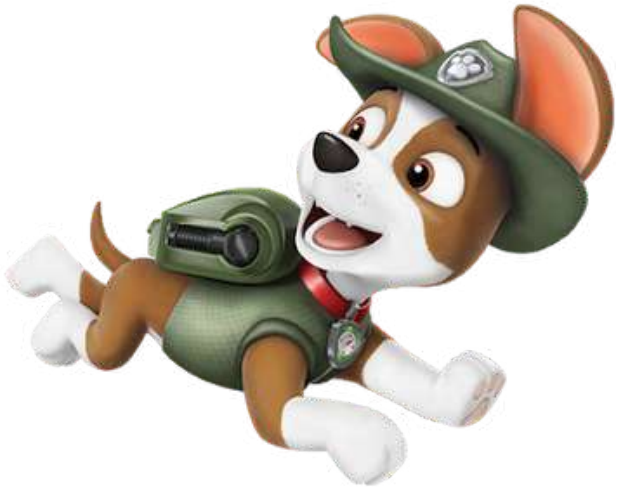

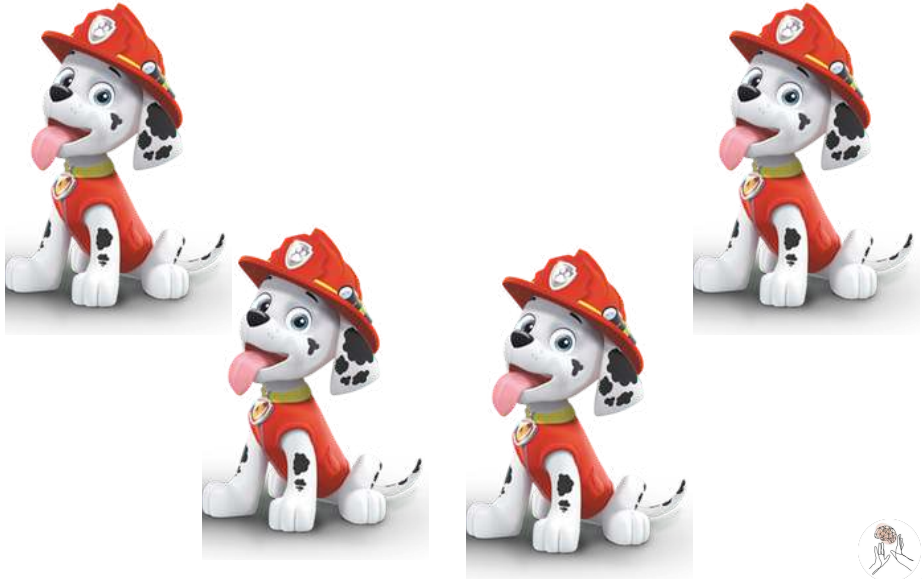

Mª Jesús Fdez. Editado Canva educación

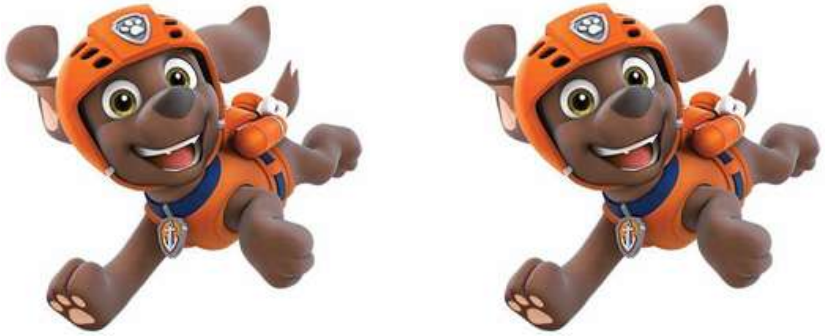

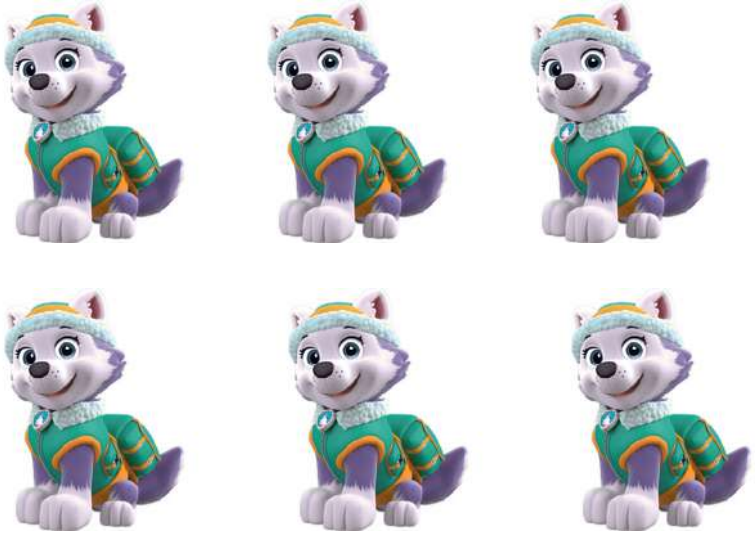

Mª Jesús Fdez. Editado Canva educación

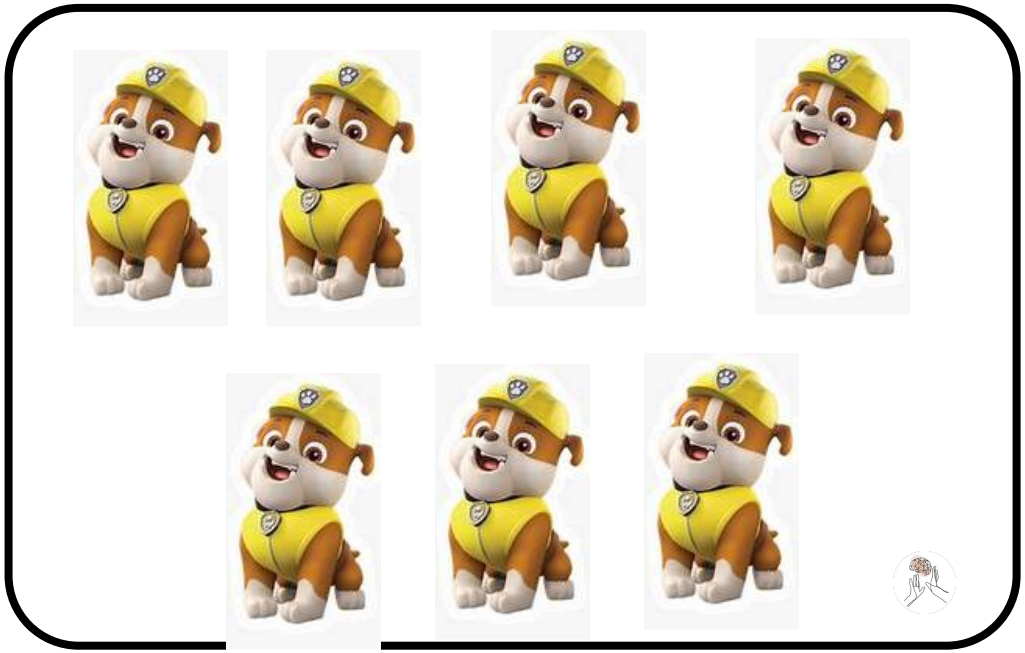

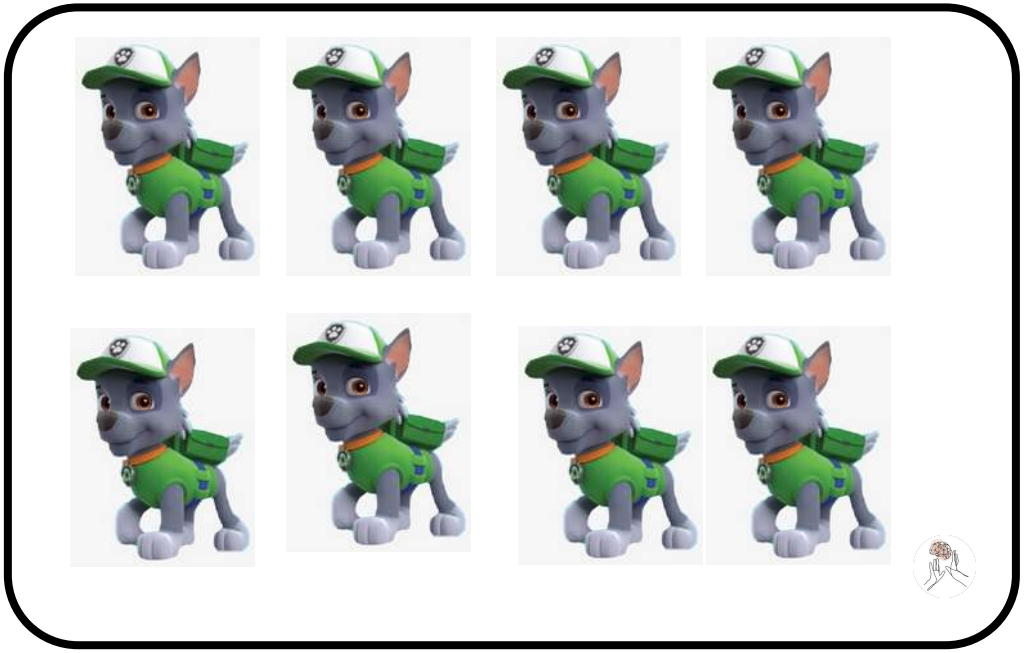

Mª Jesús Fdez. Editado Canva educación

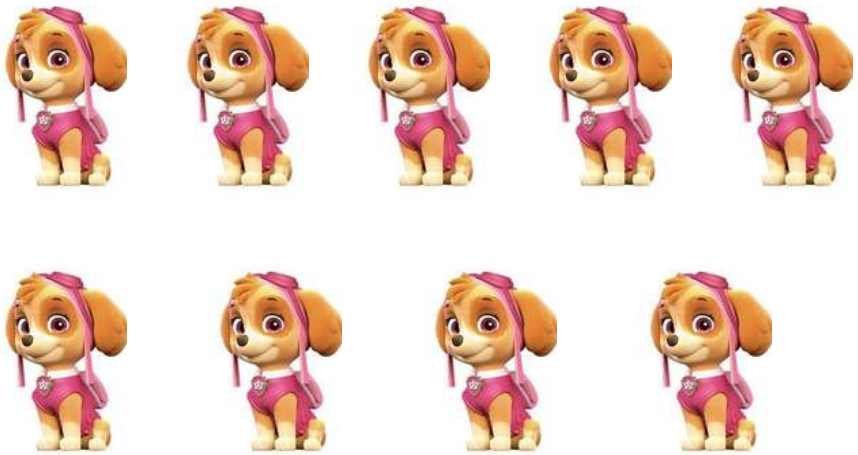

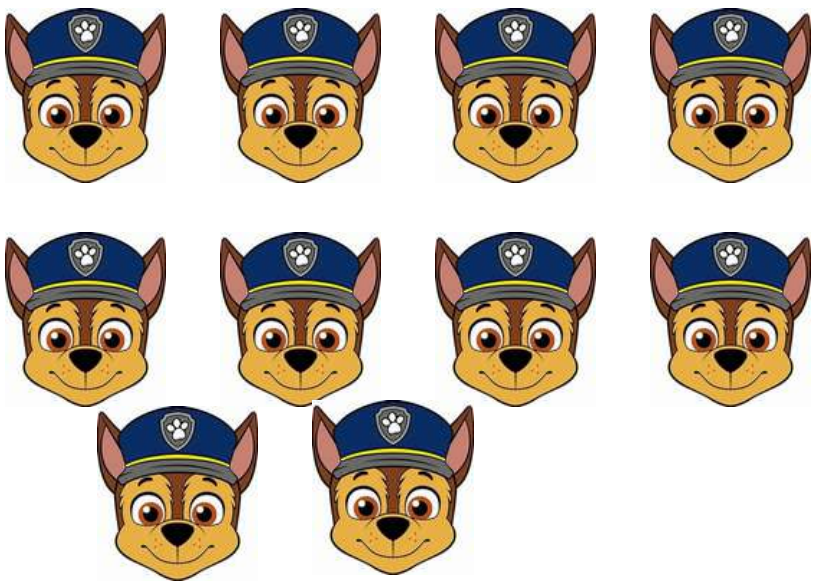

Mª Jesús Fdez. Editado Canva educación

1

2

4

6

7

9

8

10

3

5